Name _____

LESSON 5.2

Move Solid Figures

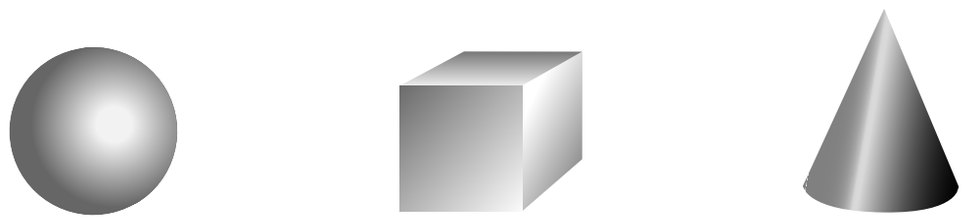

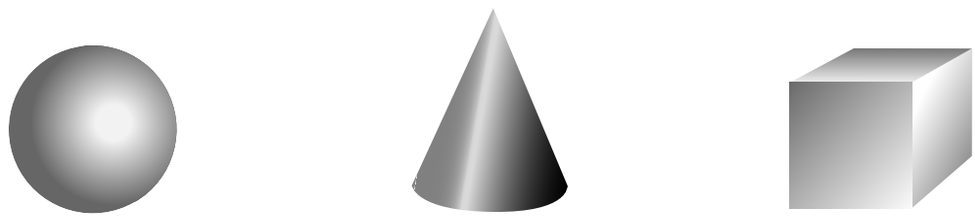

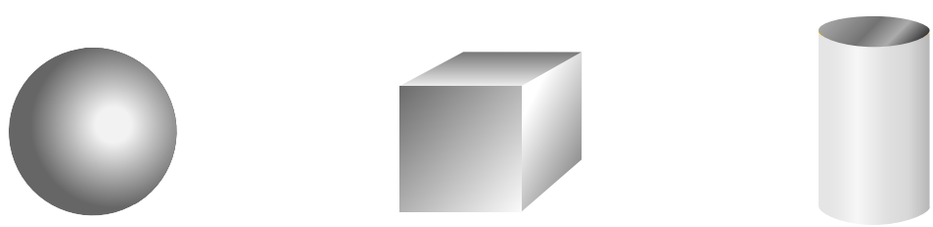

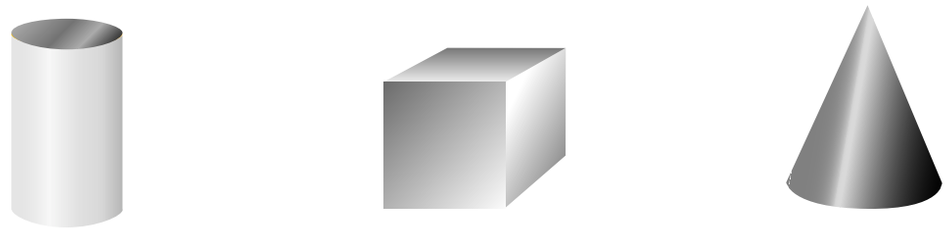

© Harcourt

- Circle the shapes that slide.
- Circle the shape that stacks.
- Circle the shapes that roll.
- Circle the shapes that roll and slide.

Name _____

LESSON 5.2

Move Solid Figures

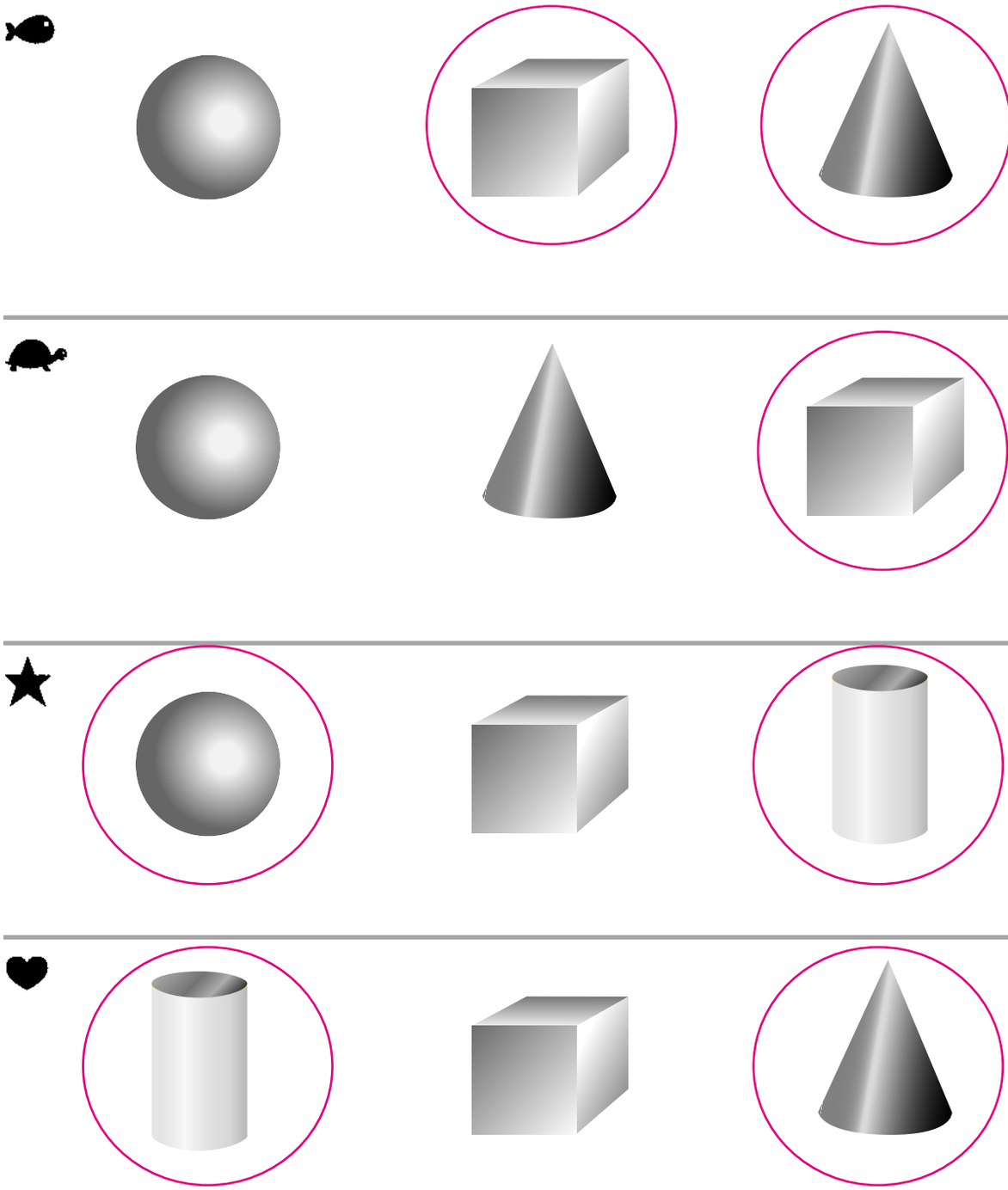

Circle the shapes that slide.
Circle the shape that stacks.
Circle the shapes that roll.
Circle the shapes that roll and slide.

© Harcourt

Name _____

LESSON 5.2

What Shape Am I?

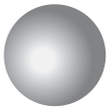

sphere

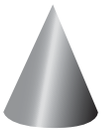

cone

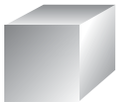

cube

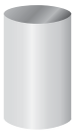

cylinder

I have one curved surface and one flat surface. I can roll and slide. Watch out for my sharp point. What shape am I?	I have two flat surfaces. I have one curved surface. I can roll, slide, and stack. What shape am I?
I have six flat surfaces. Every surface is flat with equal sides. I slide and cannot roll. What shape am I?	I am curved all over. I can roll. What shape am I?

Listen to the riddle. Answer the question and draw the shape.

© Harcourt

Name _____

What Shape Am I?

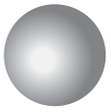

sphere

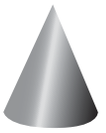

cone

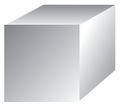

cube

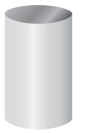

cylinder

I have one curved surface and one flat surface. I can roll and slide. Watch out for my sharp point. What shape am I? 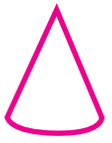	I have two flat surfaces. I have one curved surface. I can roll, slide, and stack. What shape am I? 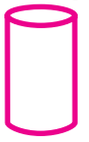
I have six flat surfaces. Every surface is flat with equal sides. I slide and cannot roll. What shape am I? 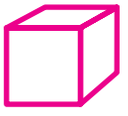	I am curved all over. I can roll. What shape am I? 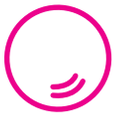

Listen to the riddle. Answer the question and draw the shape.

© Harcourt