Name _____

Reteach 5.4

Combine Plane Shapes

1

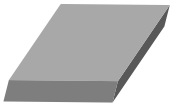

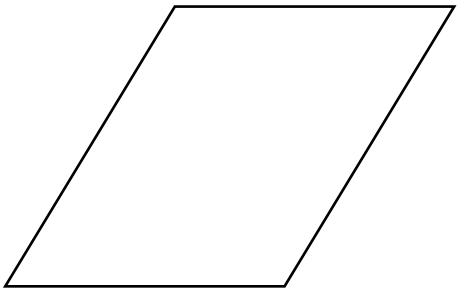

2

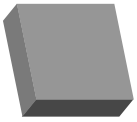

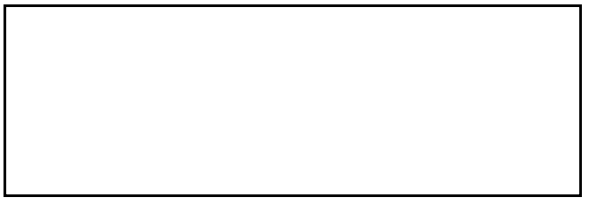

3

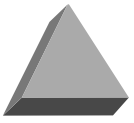

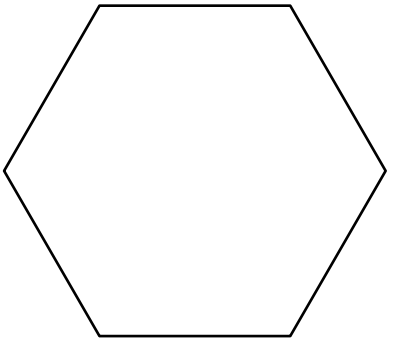

4

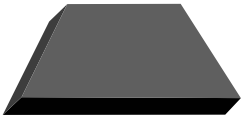

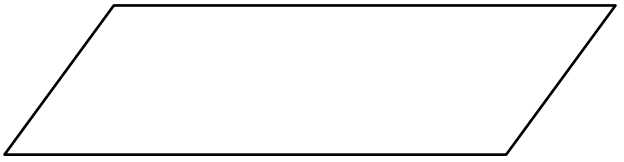

Directions: 1–4 Use pattern blocks to cover the shape. Trace the blocks to show the ones you used.

Copyright © Houghton Mifflin Company. All rights reserved.

Use with Teacher's Edition pages 90A–90D.