Name _____

Enrichment 5.7

Halves

1

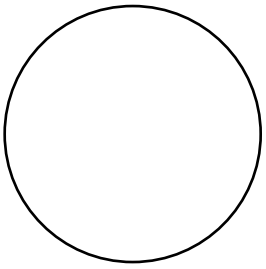

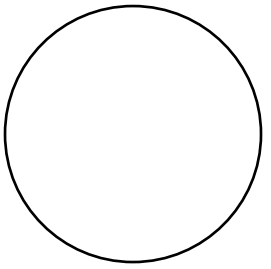

2

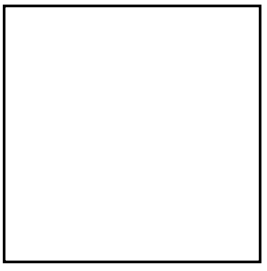

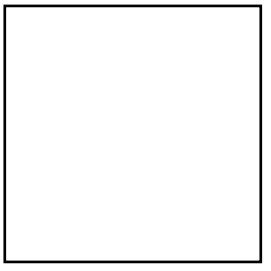

3

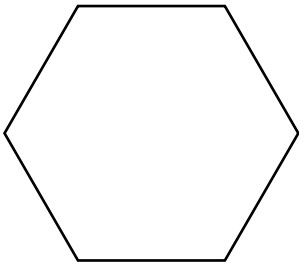

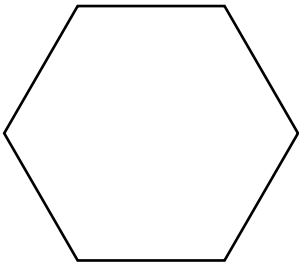

4

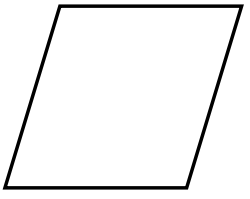

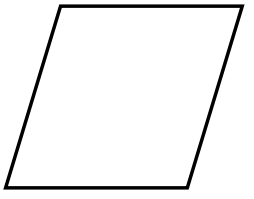

Directions: 1–4 Draw a line on each shape to show halves in two different ways.

Copyright © Houghton Mifflin Company. All rights reserved.

Use with Teacher's Edition pages 95A–96.