Name _____

1.NBT.2a

Change each set from ones into a group of ten along with ones.

There is a sample for help.

Name	Picture		Name	Picture
15 Ones	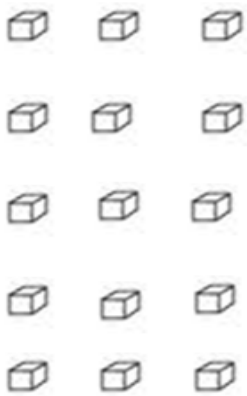	=	1 Ten with 5 Ones	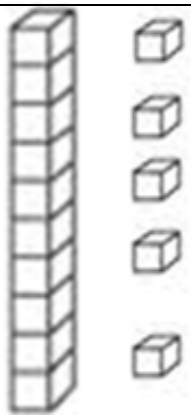
	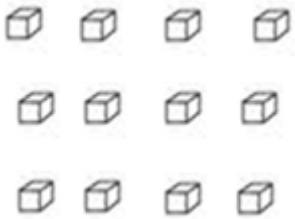	=		
	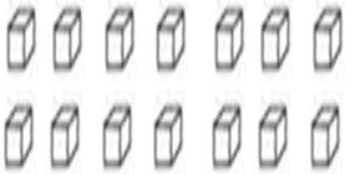	=		

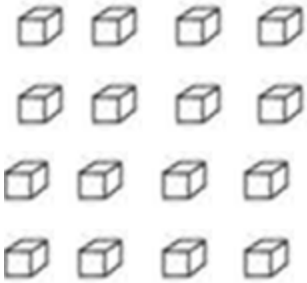

=

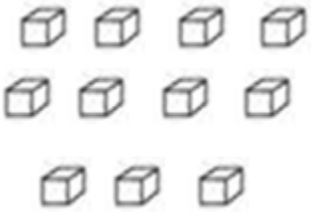

=

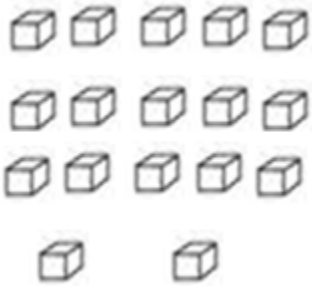

=

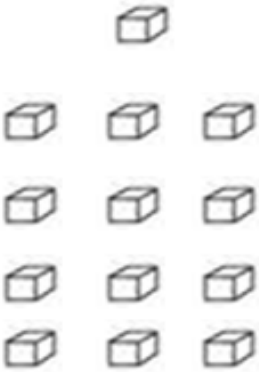

=