Name _____

Ten

Ring how many. Then write the number.

1.

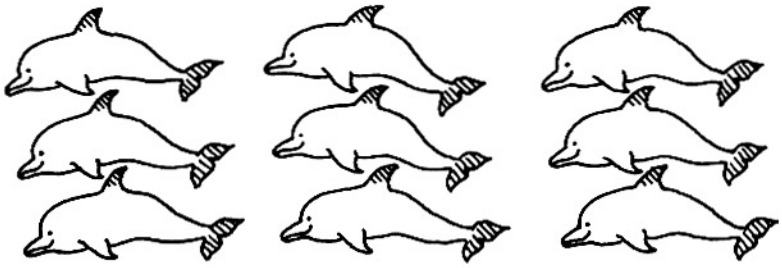

six _____

nine 9

ten _____

2.

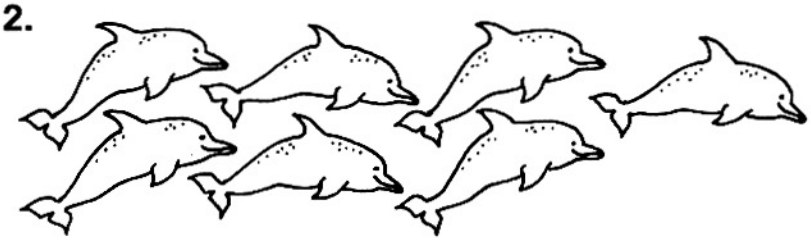

five _____

six _____

seven _____

3.

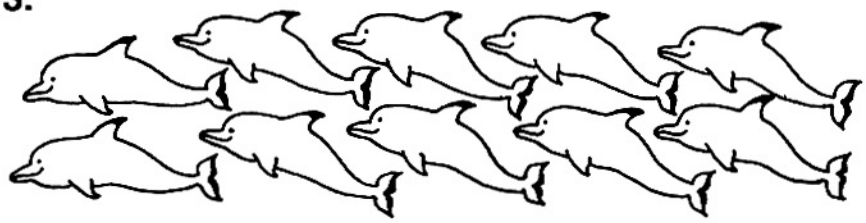

ten _____

zero _____

two _____

4.

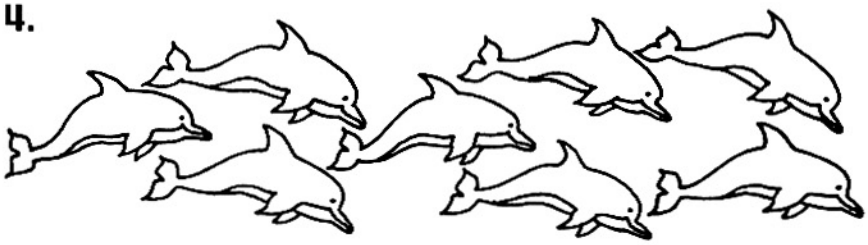

eight _____

three _____

one _____

Reasoning

5.

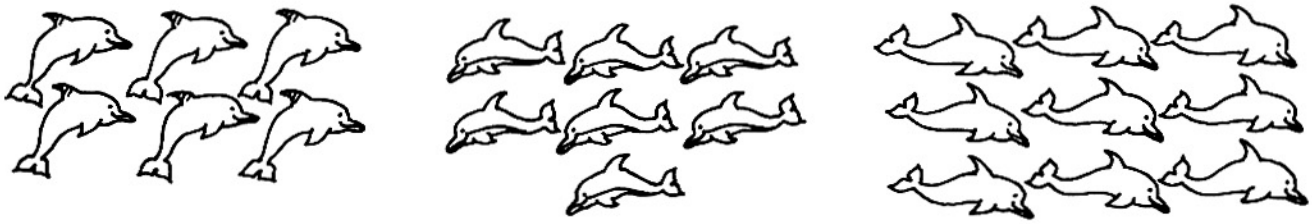

Which group of dolphins has 2 fewer than 9? Ring the group.

© Harcourt Achieve Inc. All rights reserved.

Ten

Answer Key

1. nine, 9
2. seven, 7
3. ten, 10
4. eight, 8
5. Ring middle group.

© Harcourt Achieve Inc. All rights reserved.

Meet your state standards with free blackline masters and links to other materials at **www.HarcourtAchieve.com/AchievementZone**. **Click Steck-Vaughn Standards**.