Name:_____

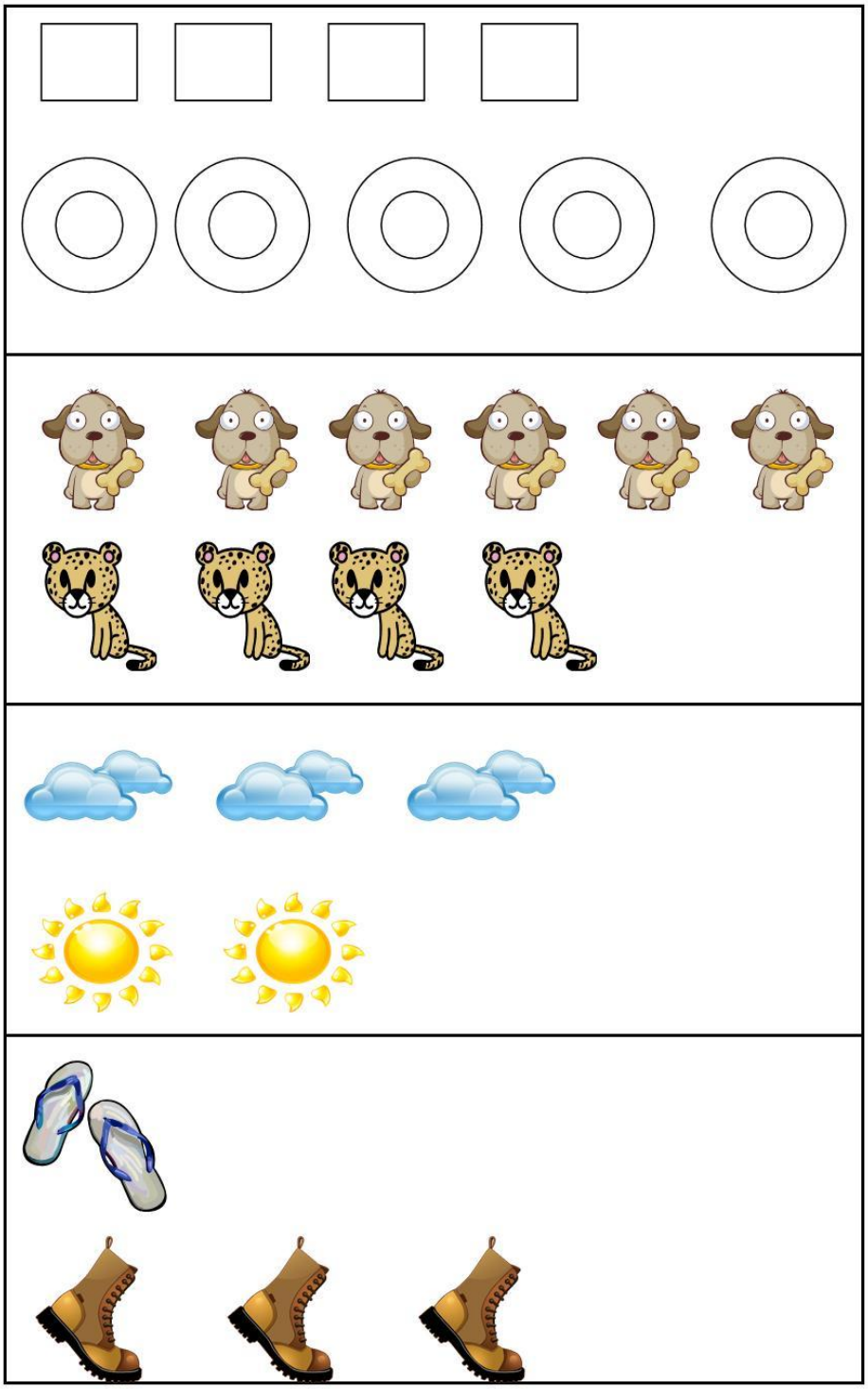

Directions: Circle the groups of items that is "greater than" and then write how many more are in the group on the line.

_____

_____

_____