Name _____

Practice 7.5

Ten

1

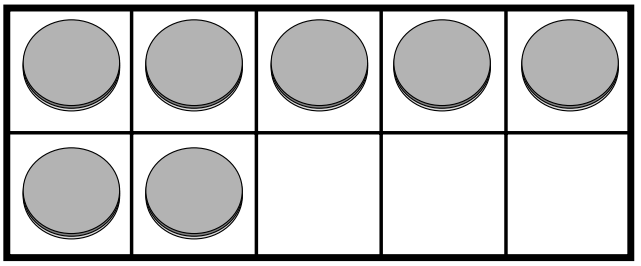

_____

_____

_____

2

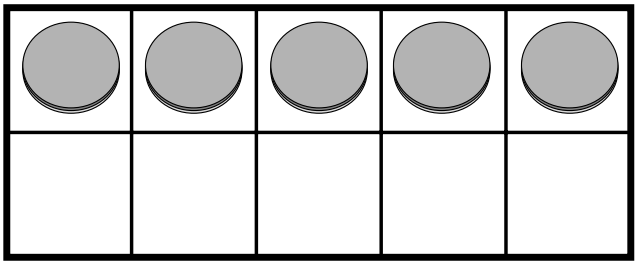

_____

_____

_____

3

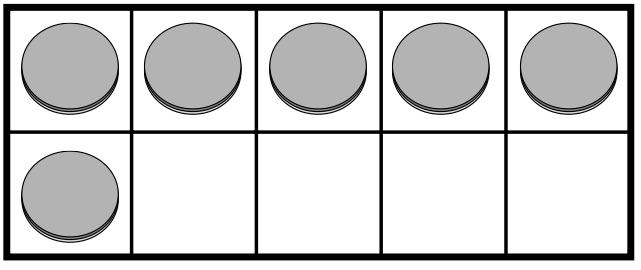

_____

_____

_____

4

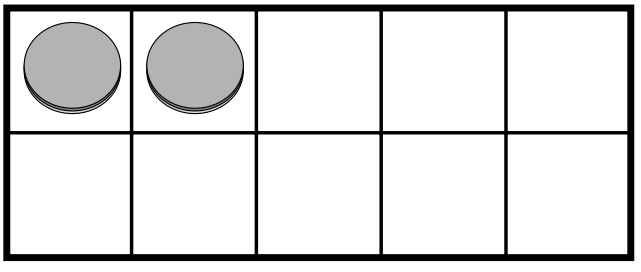

_____

_____

_____

Directions: **1–4** Draw counters in the ten-frame to make 10. Write the number.

Copyright © Houghton Mifflin Company. All rights reserved.

Use with Teacher's Edition pages 133A–134.